Pakistan Urdu School-Kingdom Of Bahrain-Primary Section
LKG Maths Revision for 3rd Term Exam 2020

Name: _____ Class: _____ Date : _____

Q.1 Write the missing numbers (0-30)

0 1					
					30

Q.2

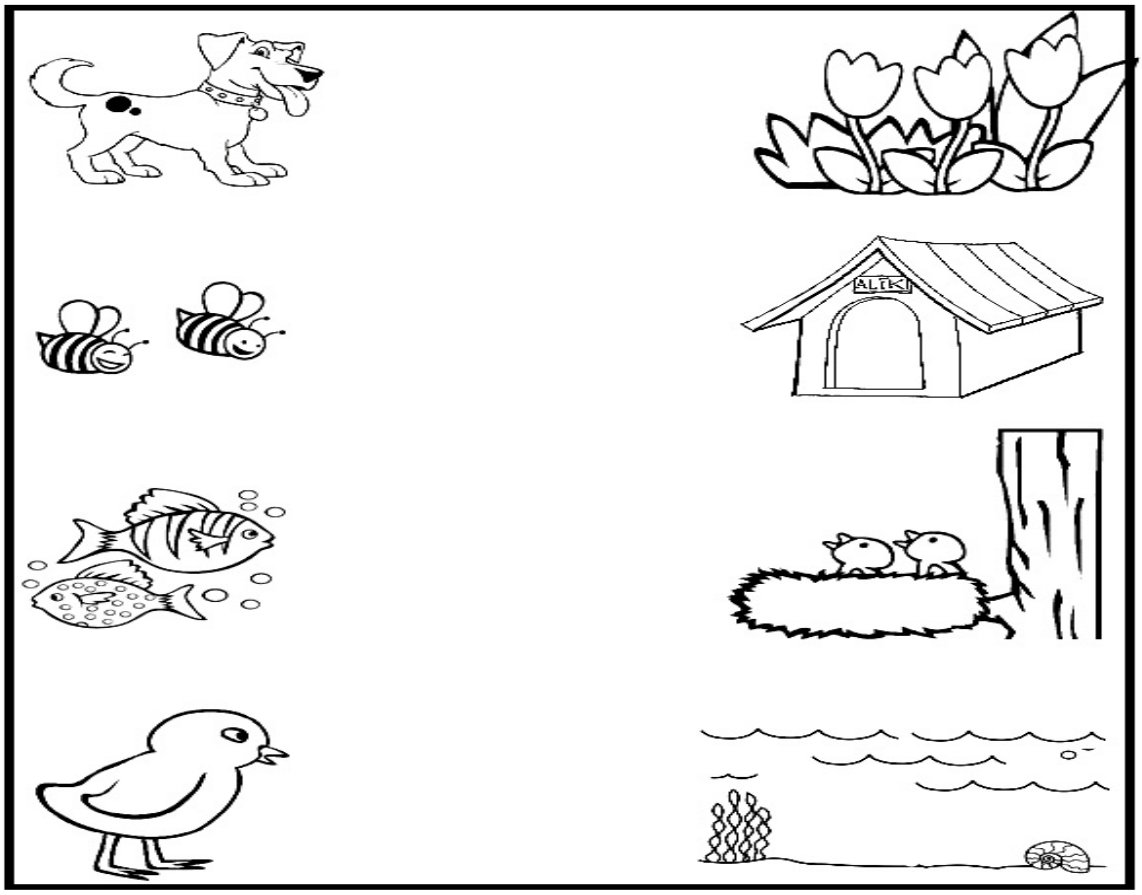

Help the animals to find its home by drawing lines towards their homes.

Q.3

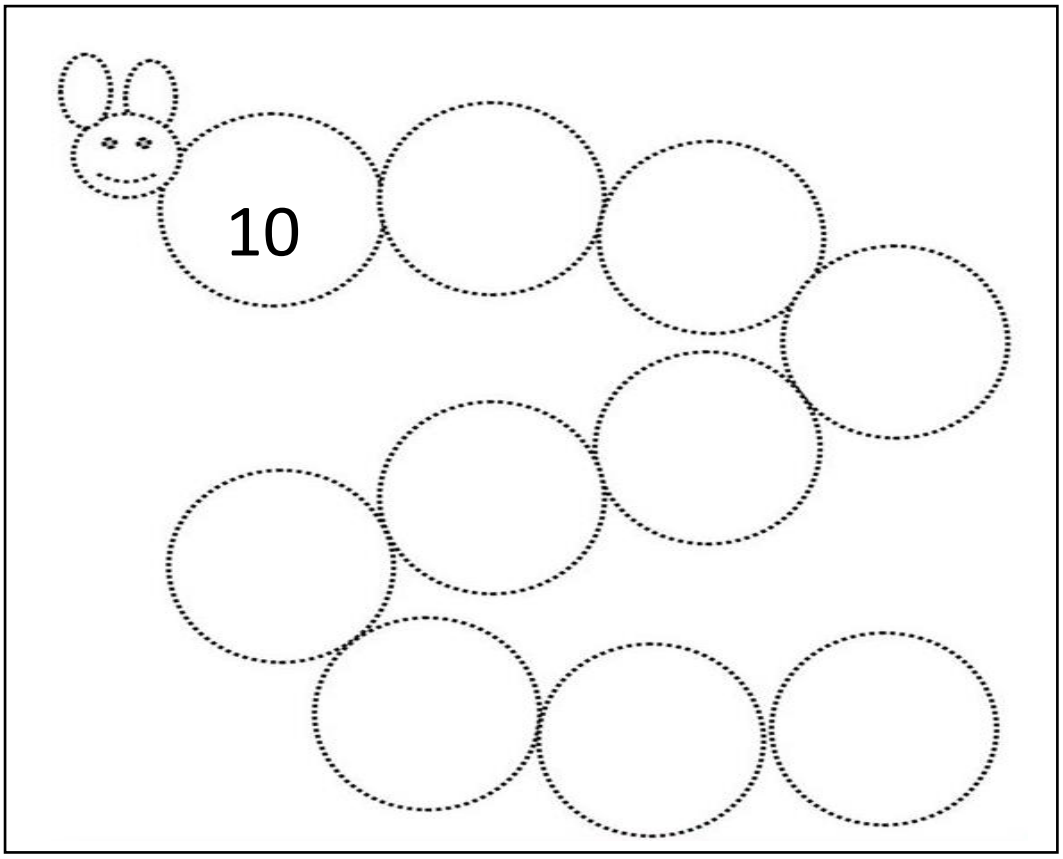

Write the backward numbers.

Q.4 Write numbers in words.

1					
2					
3					
4					
5					

Q.5

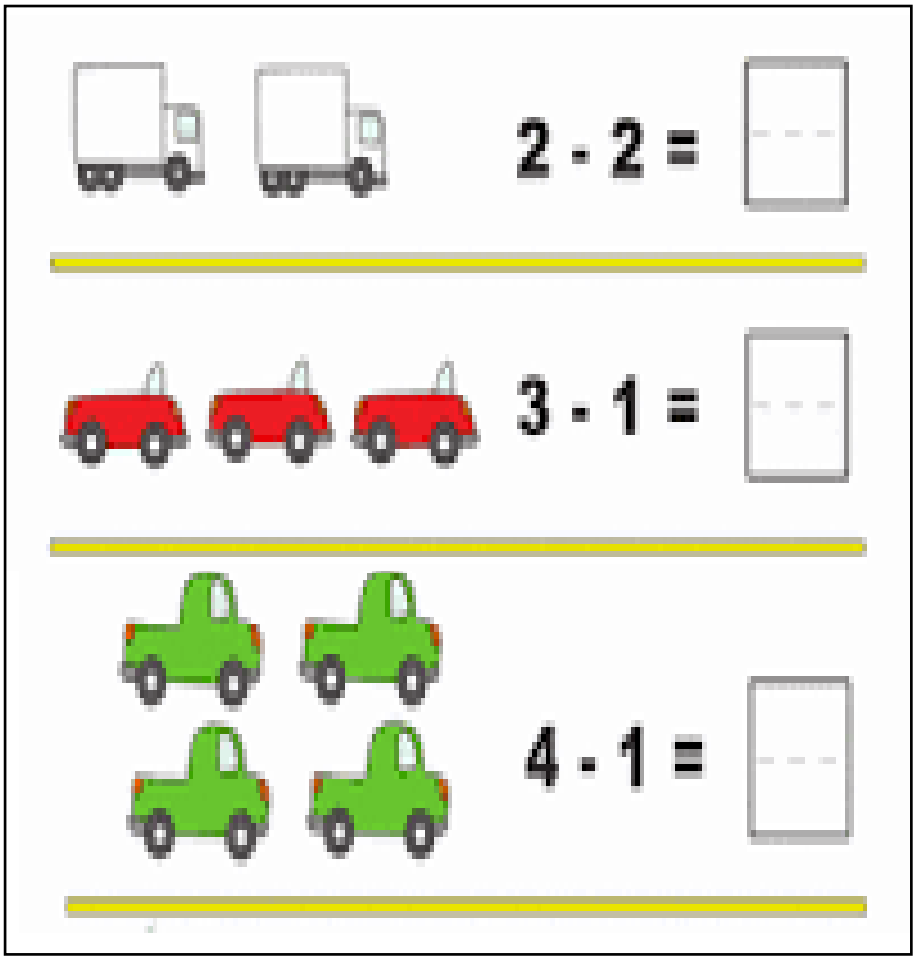

Subtract the numbers Horizontally.

Q.6

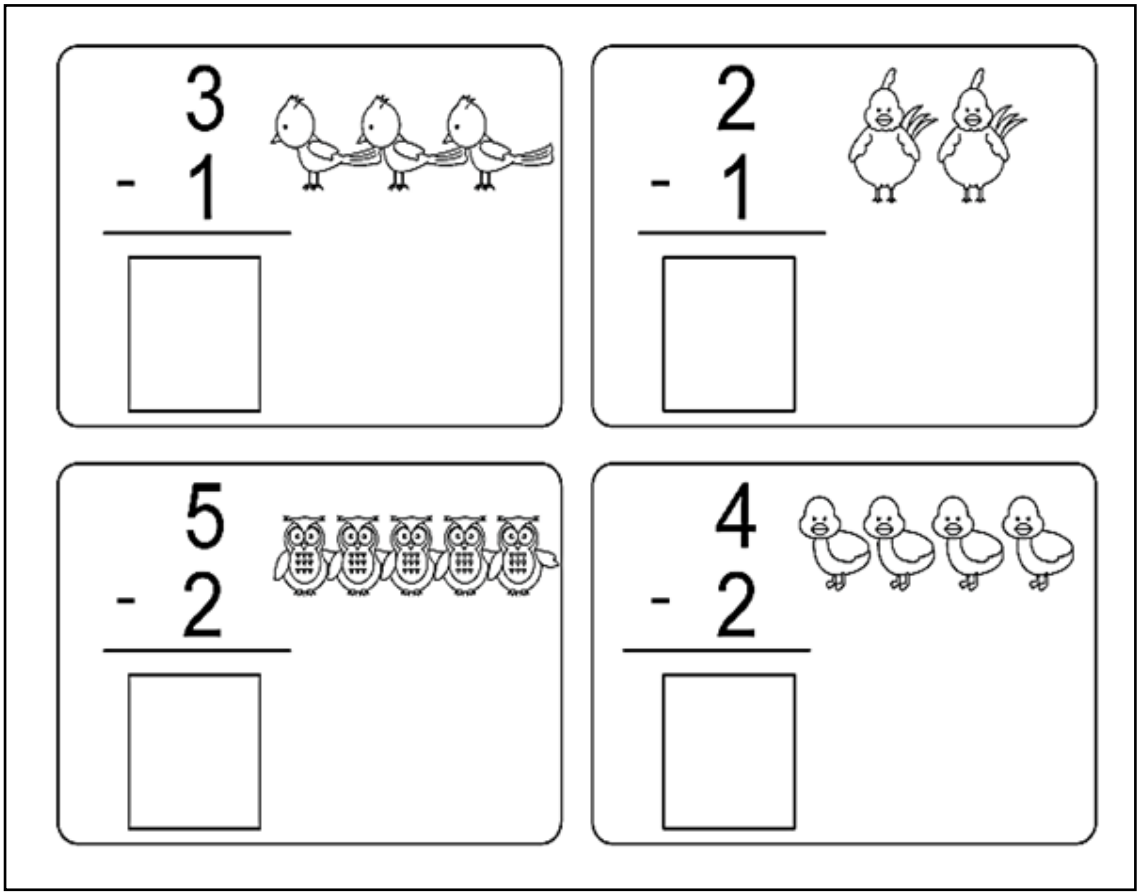

Subtract the numbers Vertically.

Q.7

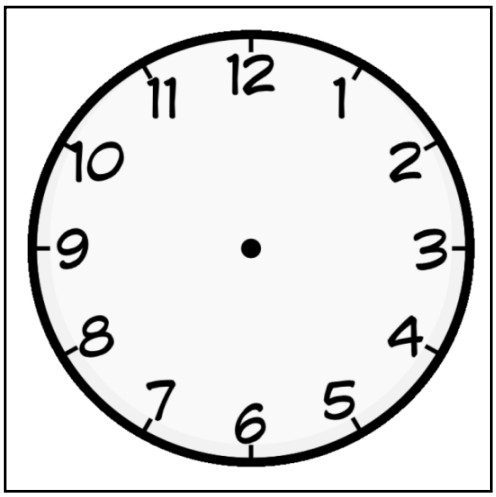

Draw the small hands towards 9 and the long hand towards 12.

Q.8

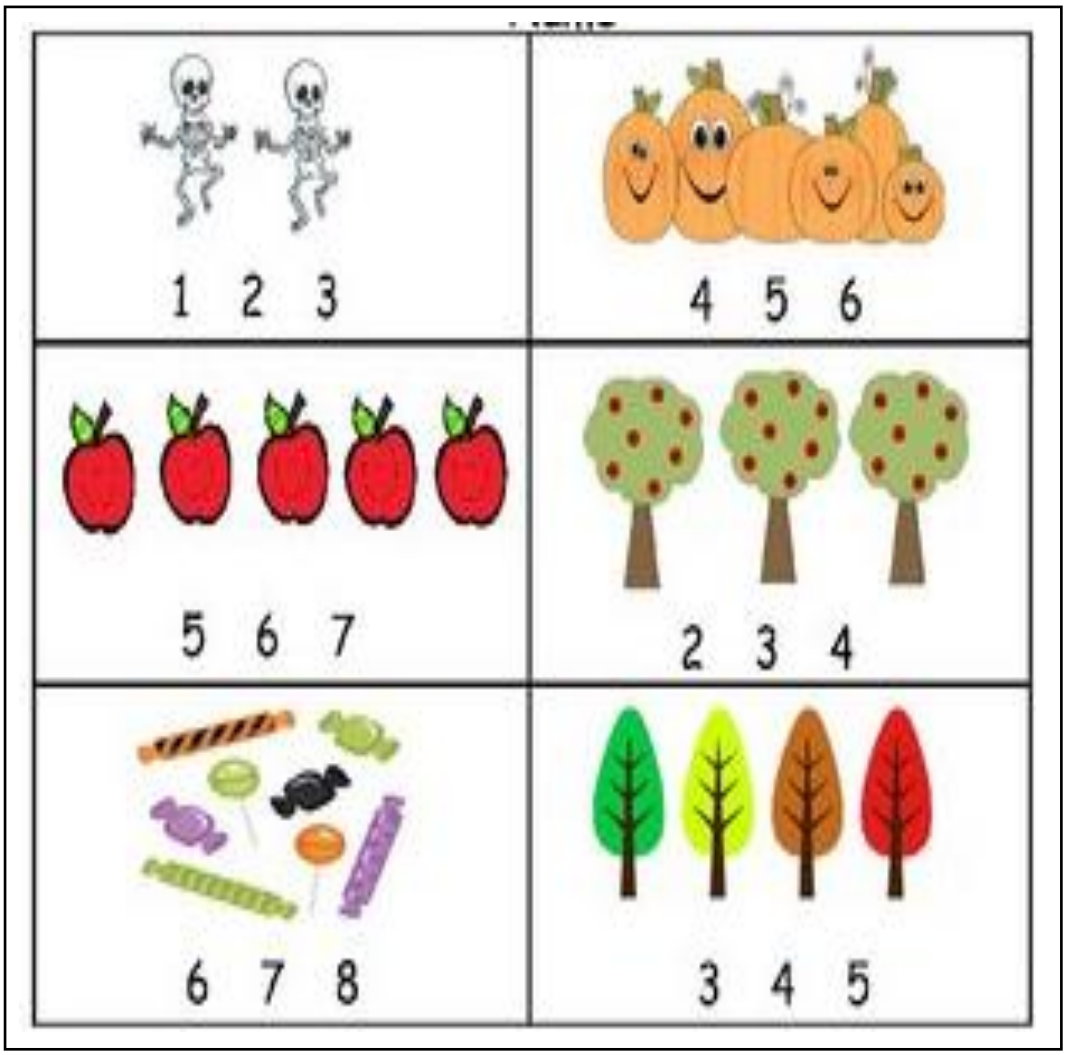

Count and circle the correct number.